Government of the Republic of Trinidad and Tobago

# MINISTRY OF EDUCATION

# Infants Activity Pack

## Week 10

## Universal Children's Day/World Children's Day

We celebrate this day on the **20th November every year**.
We remind the world that children are important and should enjoy their childhood.

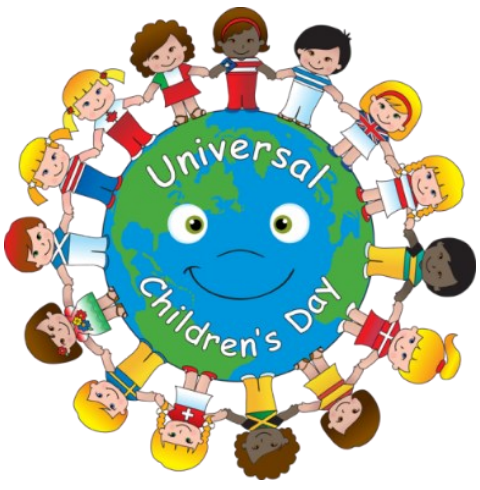

**Every child has rights.**

### Some Rights of the Child

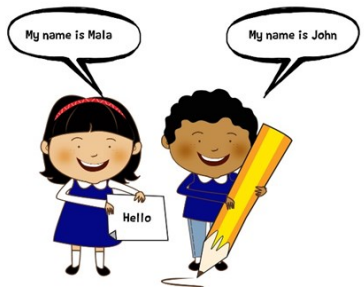


That children have the right to a **name**

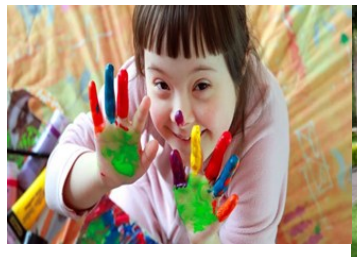

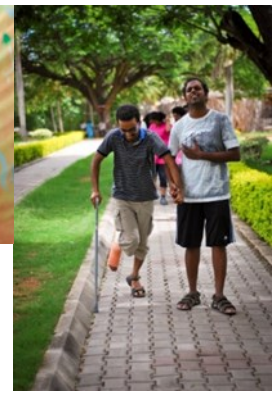

That children who are different should be **cared for and should live a full life**

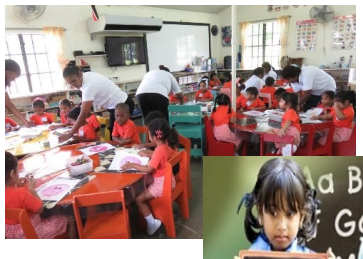

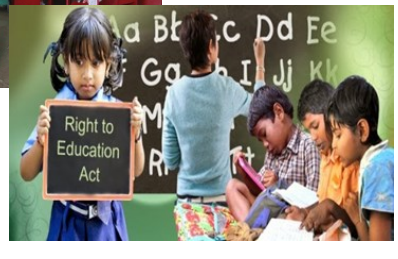


That children have the right to an **education**

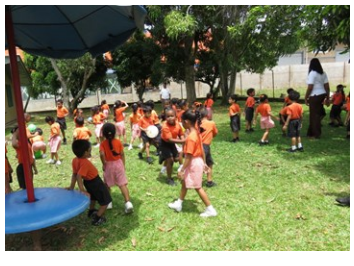

That children have the right to **rest and play**

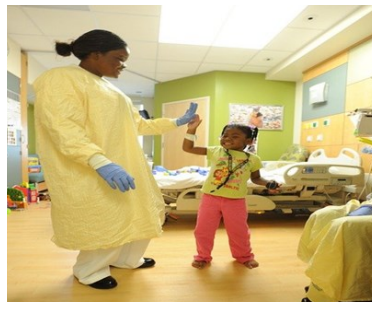

That children have the right to **good health care**

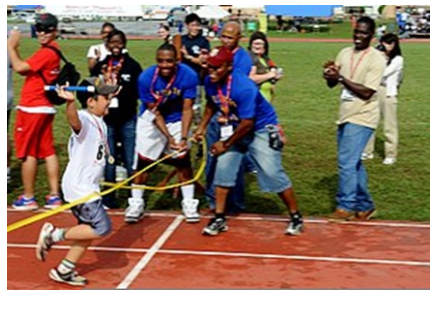

That children are to be **protected**

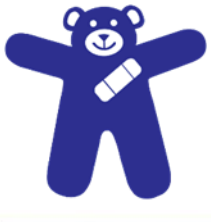

Children need to be protected

**Break the Silence**

End Child Sexual Abuse

**Children can do great things!**

# Infant 1

## The 'an' family

Write a letter from the box to complete each word below

**an**

| c | f | m | p | v |
|---|---|---|---|---|

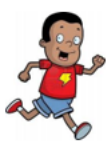
ran

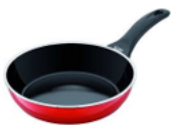
___an

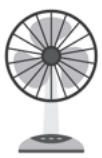
___an

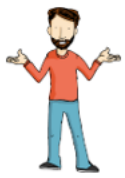
___an

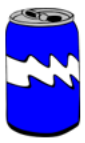
___an

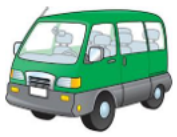
___an

Read these sentences.

Dan is the man in the van.

He ran with the can and the pan.

## Addition Practice

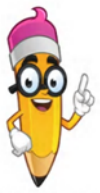

Remember: When we add we join groups of objects together. We count to get the total number of objects.

Read the problems.

Then complete answers.

| | |
|---|---|
| There are 4 candy canes in one pack. There are 2 candy canes in another pack. How many candy canes are there in total?<br><br>Answer: _____ candy canes | 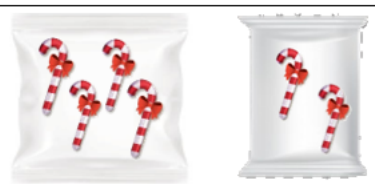 <br>4 add 2 equal _____ |
| There are 5 light bulbs on each of two strings. How many light bulbs are there in total?<br><br>Answer: _____ light bulbs | 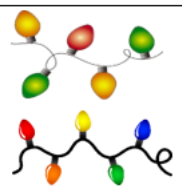 <br>5<br>add<br>5<br>equal_____ |
| Emilio has 7 cherries.<br>Oma has 3 cherries.<br>How many cherries do they have in total?<br><br>Answer: _____ cherries | Complete the drawings and put in the numerals.<br>☐<br>add<br>☐<br>equal _____ |

## Sight Words

| Say the word | is | and | the |
|---|---|---|---|
| Spell it! | i-s ⇩ is | a-n-d ⇩ and | t-h-e ⇩ the |
| Colour it! | is | and | the |
| Trace it! | is | and | the |
| Circle it! | is as is sit is | and and can end and | het the at the the |

## Making an Object Chart

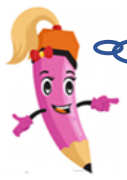

An **object chart is** made up **of real objects.**
These objects are arranged to show **data** or **information.**

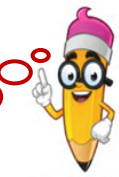

You can make **object charts** using objects around your home. Ask Mummy or Daddy to help you.

**Sort** your toys by colour and make an object chart!

Problem:

Mummy needed some ice- cream bowls for Mia's birthday party.

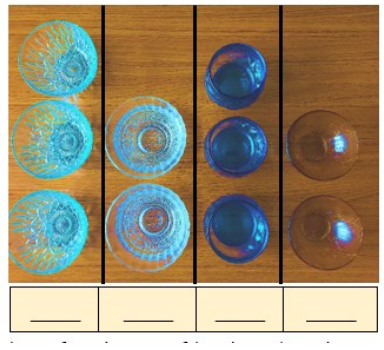

This is a picture of the **object chart** showing the bowls Mummy used.

Ice-Cream Bowls

1. Write the number of each type of bowl used, in the spaces provided.
2.

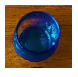

Circle the bowls that are the **same in number** as these bowls.

3. Did Mummy have enough bowls to serve ice-cream to Mia and her 9 friends? Circle Yes or No. Explain your answer. You can use a drawing.

# Infant

## Long 'o' – Phonemic Awareness

We can hear the long 'o' sound in the names of these pictures.

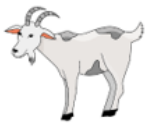
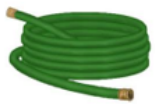
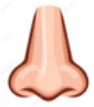

Circle the six (6) pictures with names that have the long 'o' sound.

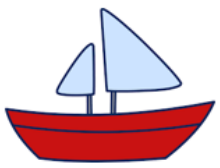
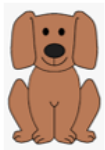
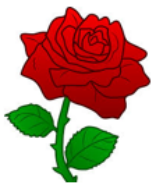
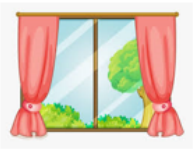
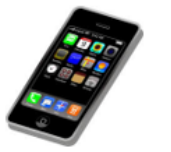
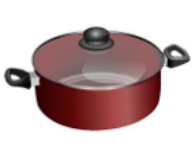
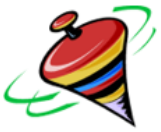
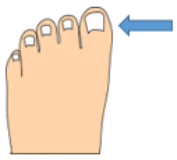
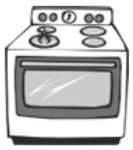

## Sequencing

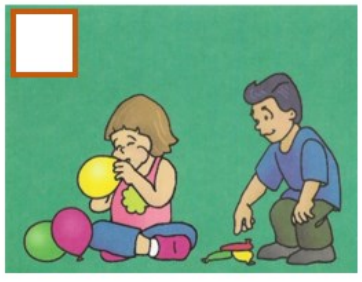

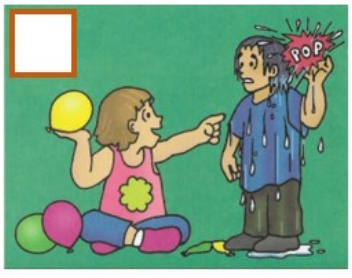

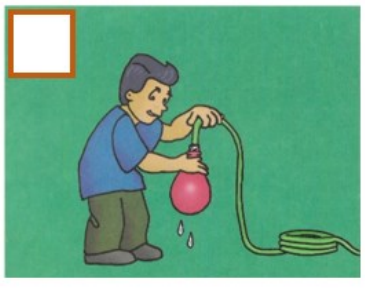

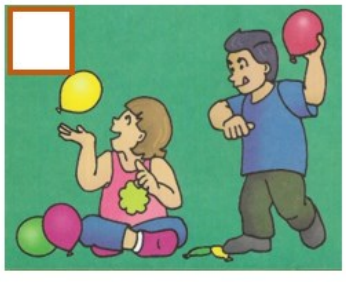

Look at the pictures. Write **1, 2, 3** or **4** in the boxes to put the story in order.

Tell the story to someone.

Read the questions and say the answers.

- What was the boy trying to do?
- Do you think this story is funny?
- Give a reason for your answer.

## Let Us Make a Picture Chart

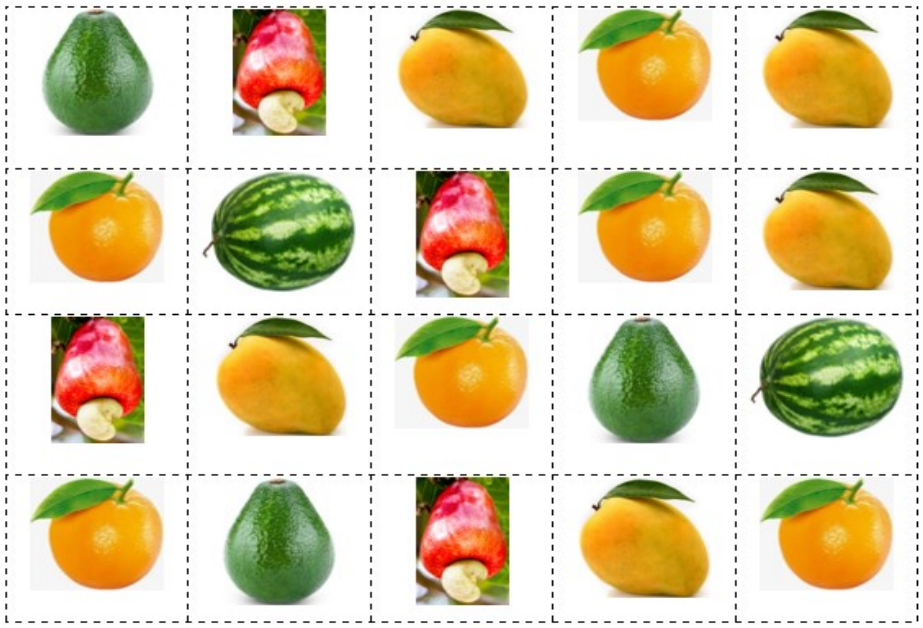

The fruits shown below were bought at the market.
Each picture represents **ONE (1)** fruit.
Cut out the pictures and stick them into the blank chart to make a picture chart.

**Fruits Bought at The Market**

| | Mango | Avocado | Orange | Watermelon | Cashew |
|---|---|---|---|---|---|
| 6 | | | | | |
| 5 | | | | | |
| 4 | | | | | |
| 3 | | | | | |
| 2 | | | | | |
| 1 | | | | | |

# Children: Making a Difference

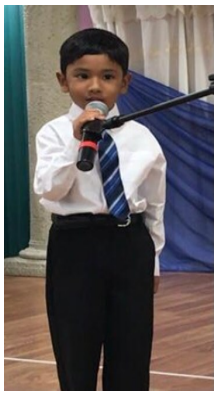

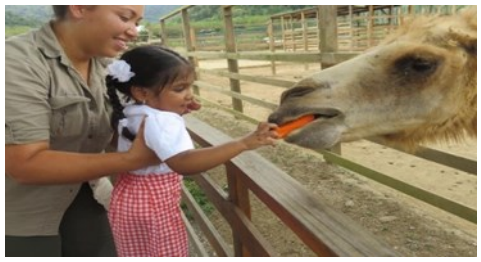

Children can share **what they think with others**

Children can **help animals**

Children can help **save the environment**

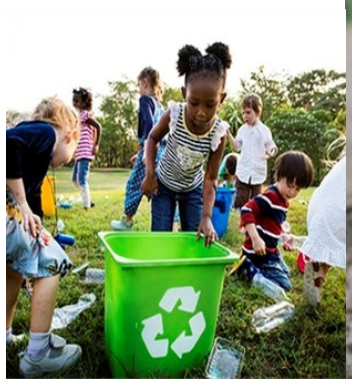

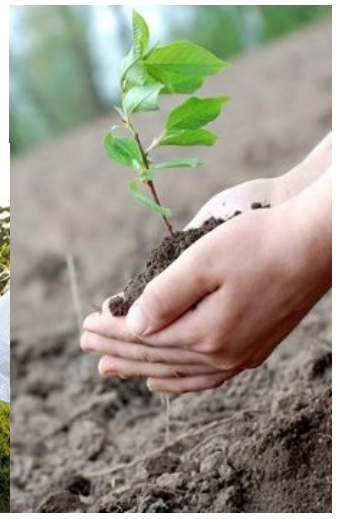

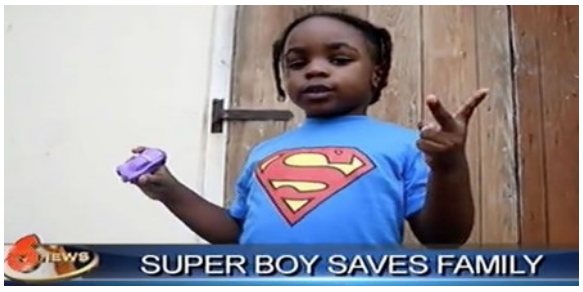


Children can **help people**

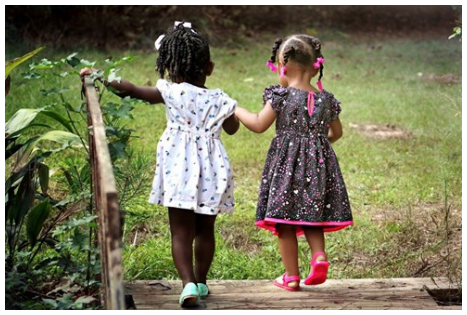

Children can **help each other**

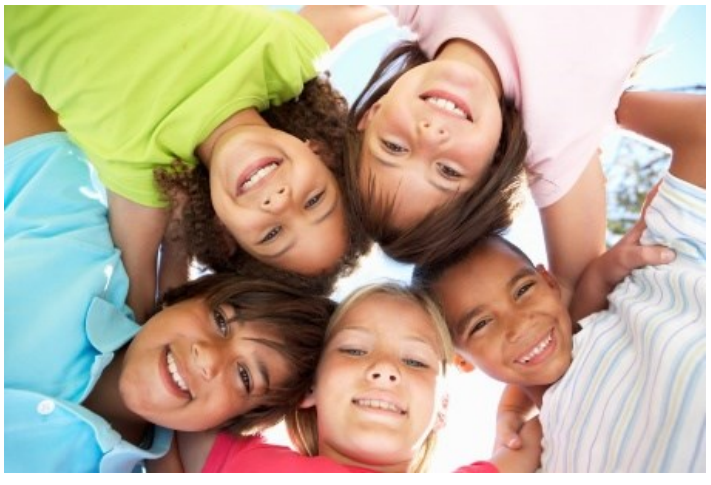

Every child is important. Let us **ALL-parents and guardians, teachers, care-givers and neighbours** work together so that children are given their rights.

Every child should be the best they can be.

**Children should:**

- Do their homework
- Show respect
- Let someone know what you need
- Attend your classes

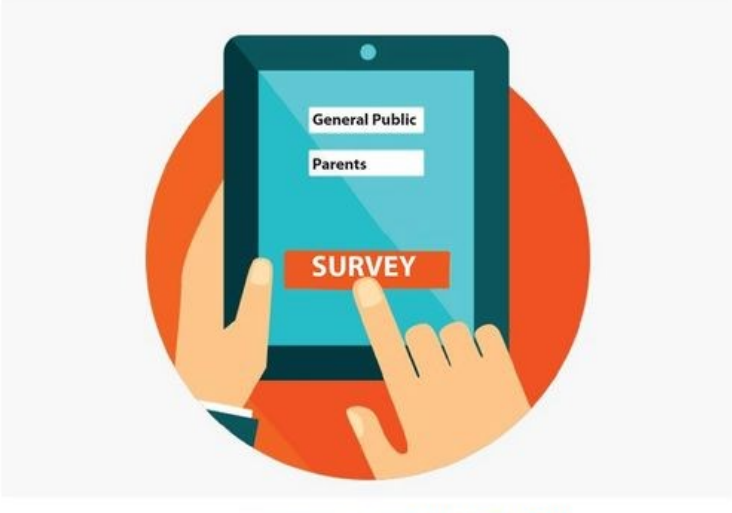

NATIONAL CONSULTATION 2020
- TRANSFORMING EDUCATION -

Have your say and participate in the online surveys

Visit www.moe.gov.tt/NCE2020

Transforming Education...It takes a village!

www.moe.gov.tt facebook/MoeEduTT @Ministry of Education-TT @MoeEduTT @ministryofeducationtt